Date : _____ Name : _____

Score : _____

# Choose the Correct Shape

**Which of these is a Pentagon ?**

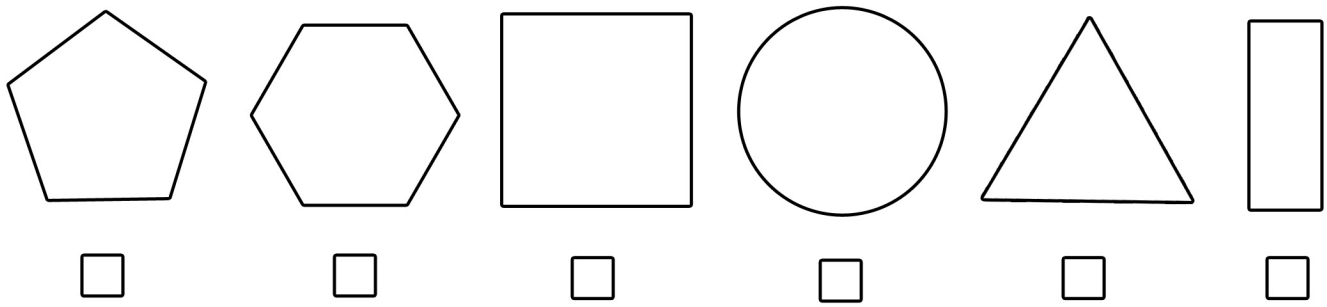

**Which of these is a Circle ?**

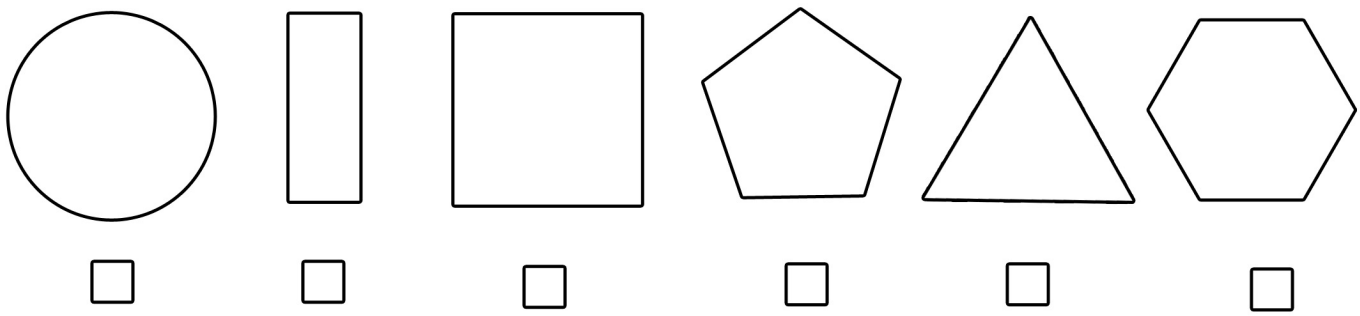

**Which of these is a Triangle ?**

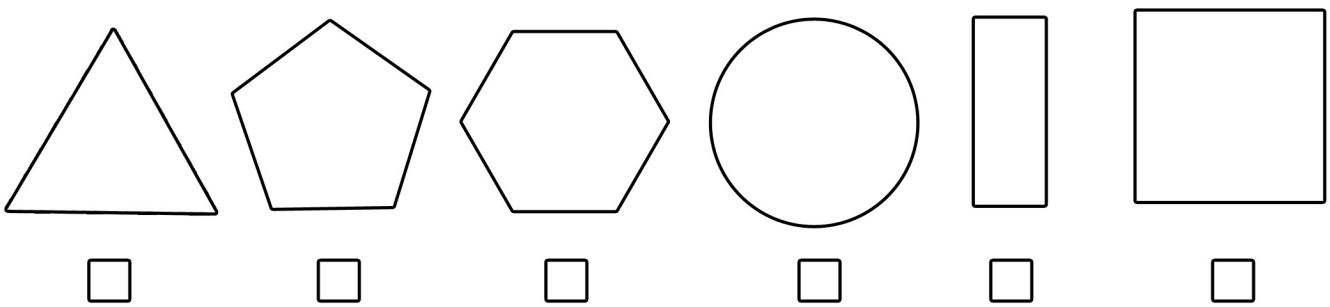