Date : _____ Name : _____

Score : _____

Choose the Correct Shape

Which of these is a Hexagon ?

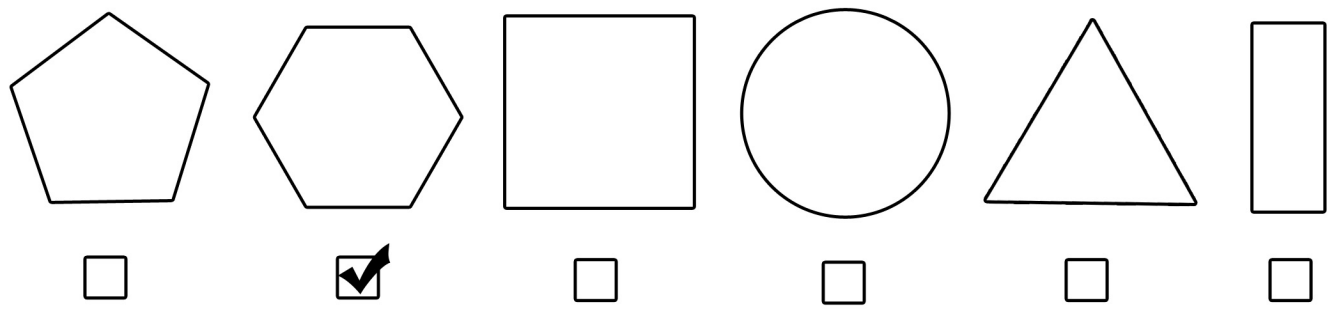

Which of these is a Square ?

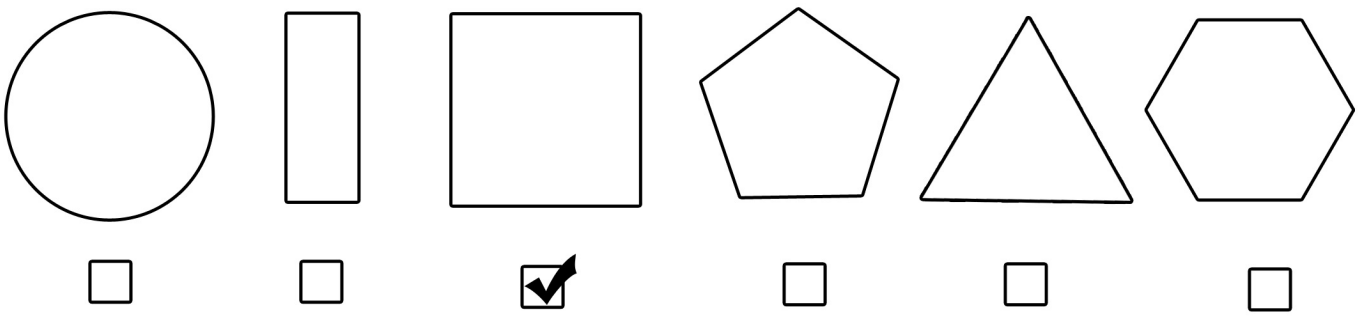

Which of these is a Rectangle ?

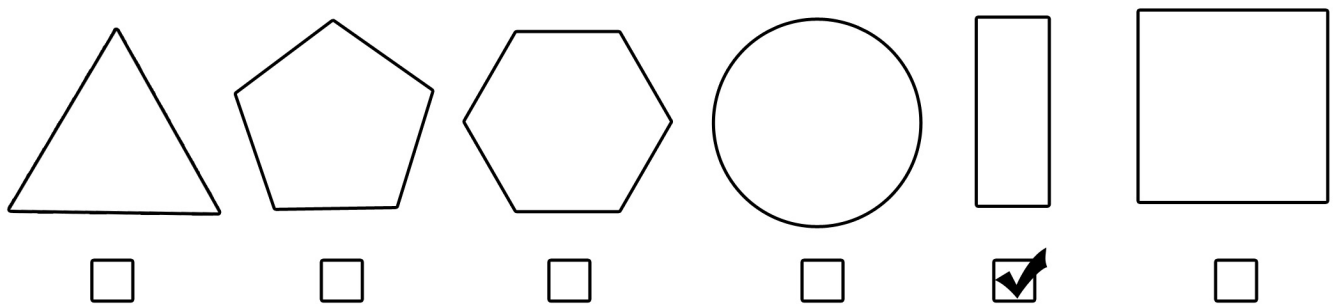